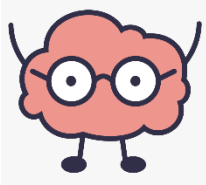

Find the change from 20p and draw two ways to make the change.

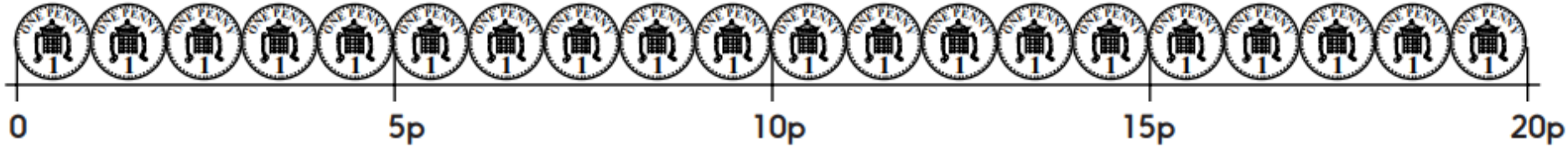

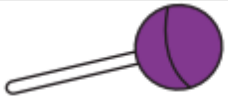	12p	20p - 12p =	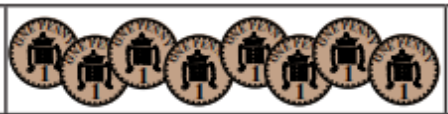	
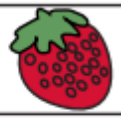	14p	20p - 14p =		
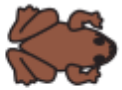	17p			
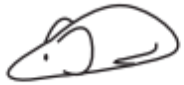	11p			
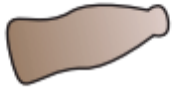	5p			
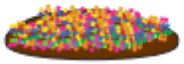	10p			
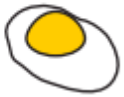	13p			
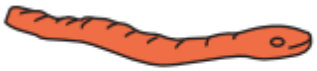	8p			